NUPIEŠK IR NUSPALVINK.

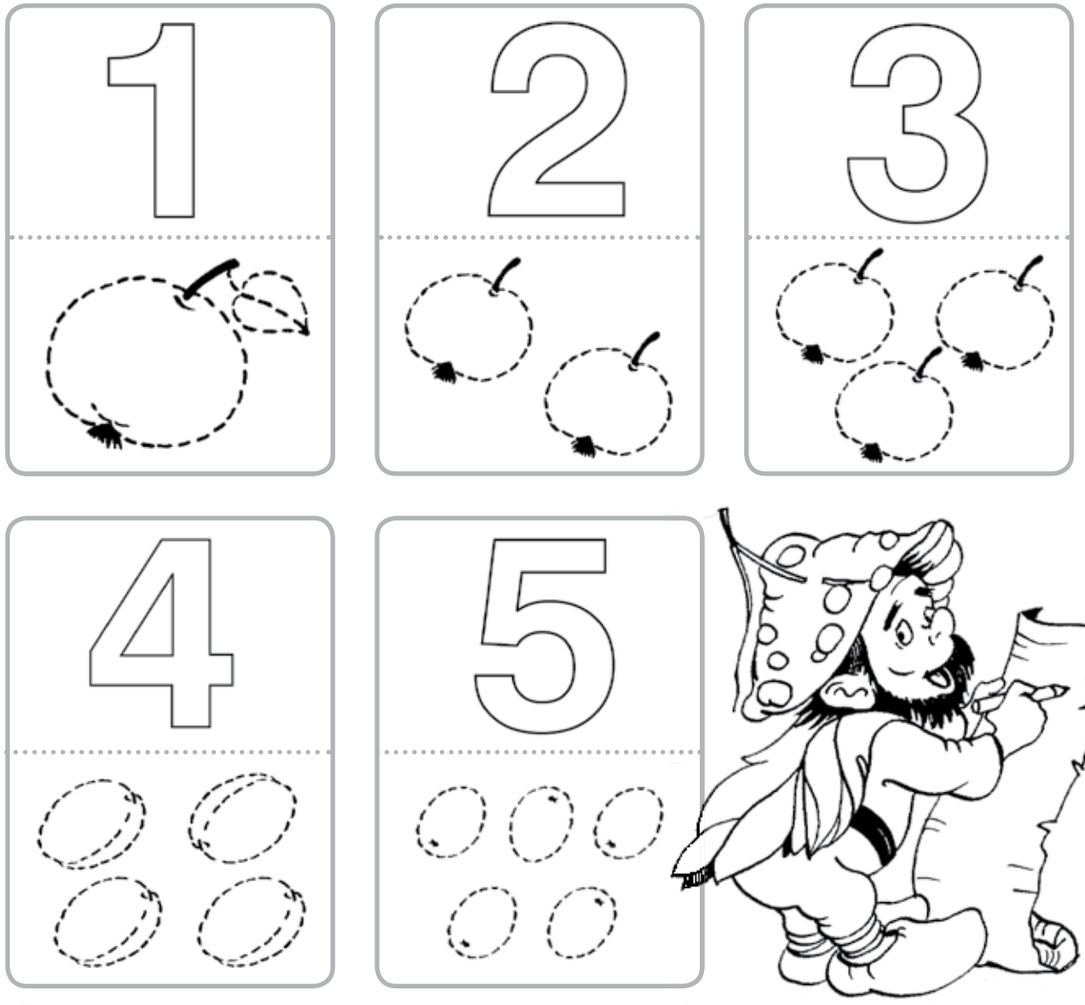

PASIMOKYK RAŠYTI SKAITMENĮ 1.

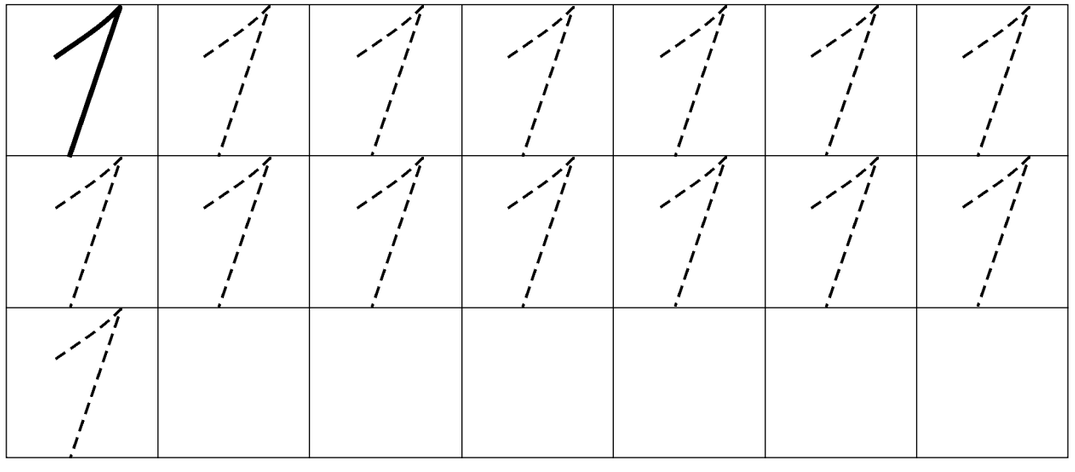

NUPIEŠK ANT ŠAKOS TIEK OBUOLIŲ,
KOKS SKAIČIUS PARAŠYTAS.

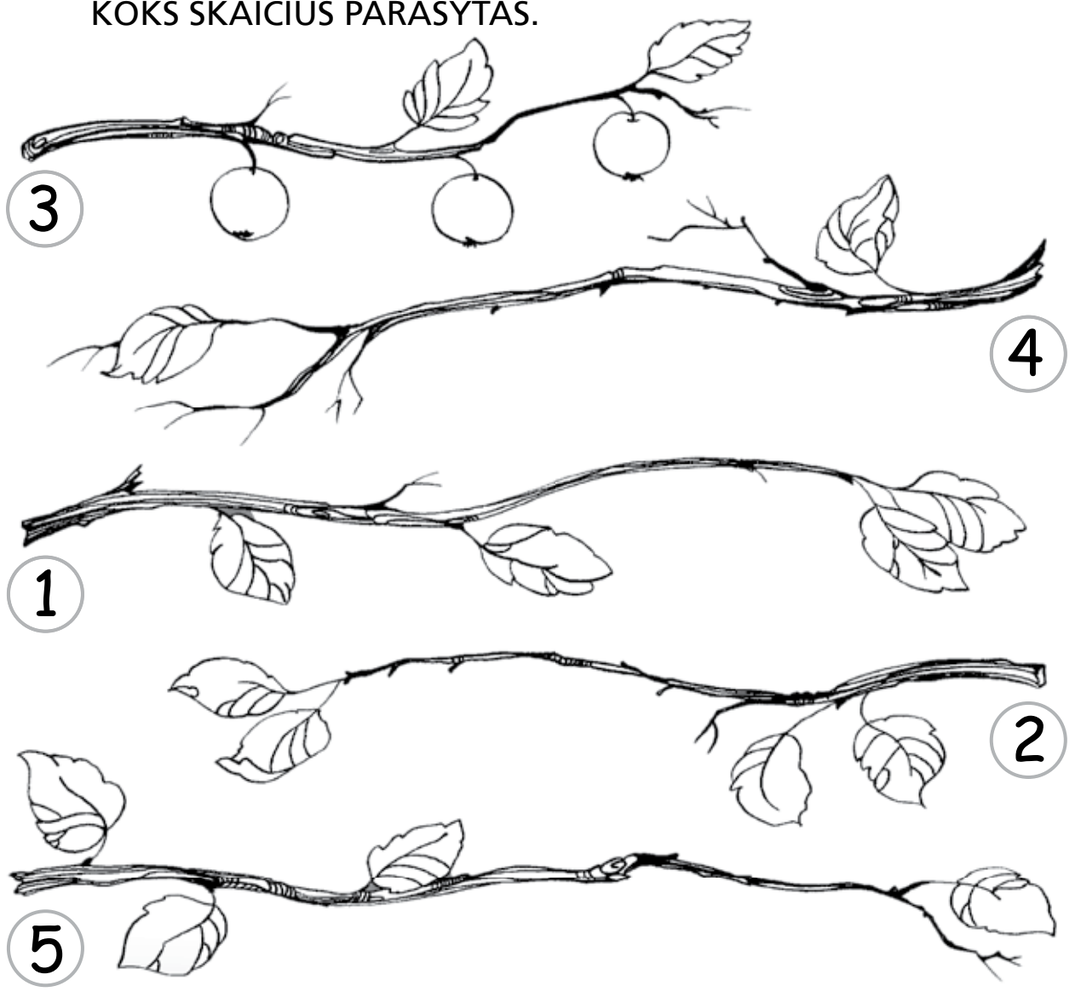

PASIMOKYK RAŠYTI SKAITMENĮ 2.

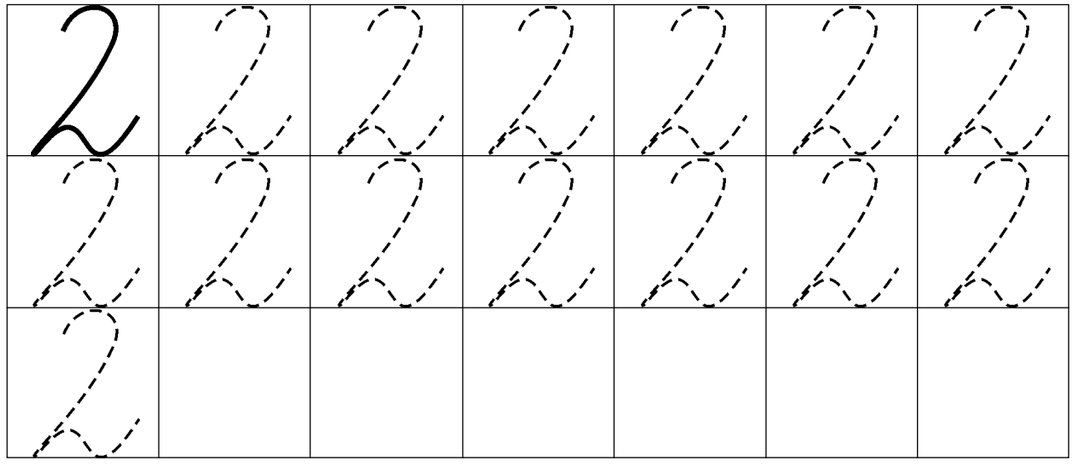

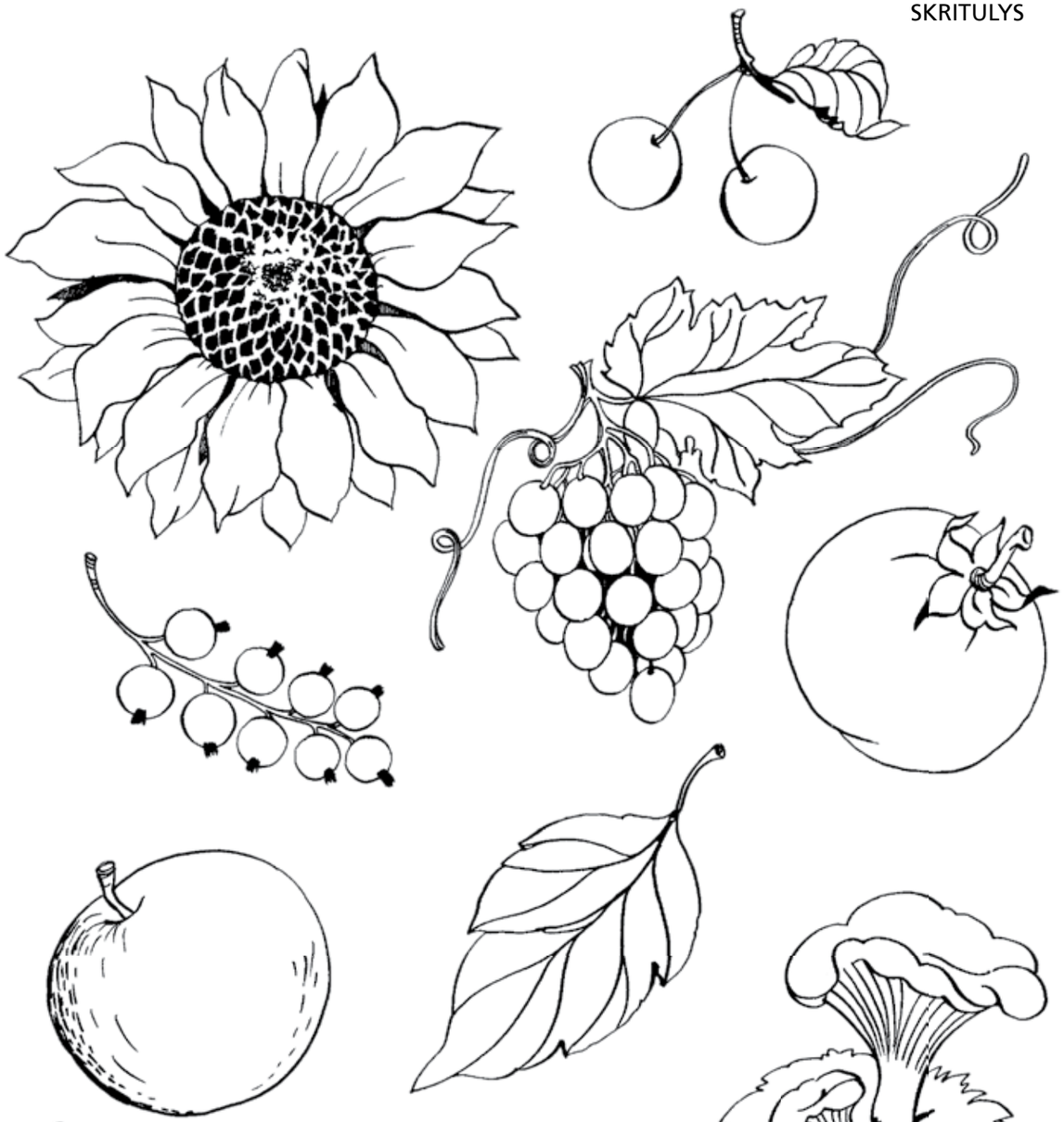

SURASK Į SKRITULĮ PANAŠIUS DAIKTUS.
NUSPALVINK JUOS.
PASAKYK, KUR KAS AUGA.

SKRITULYS

NUBRĖŽK APSKRITIMUS.
SKRITULIUS NUSPALVINK.

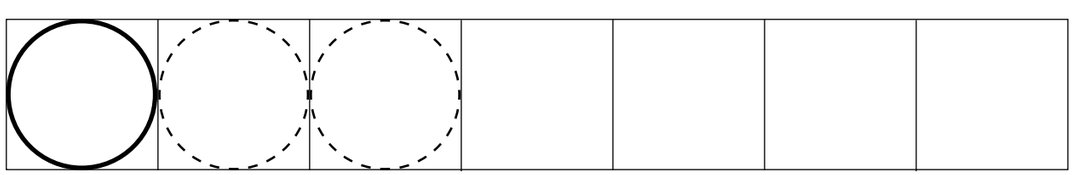

NUPIEŠK TIEK OBUOLIŲ, KOKS SKAIČIUS PARAŠYTAS.

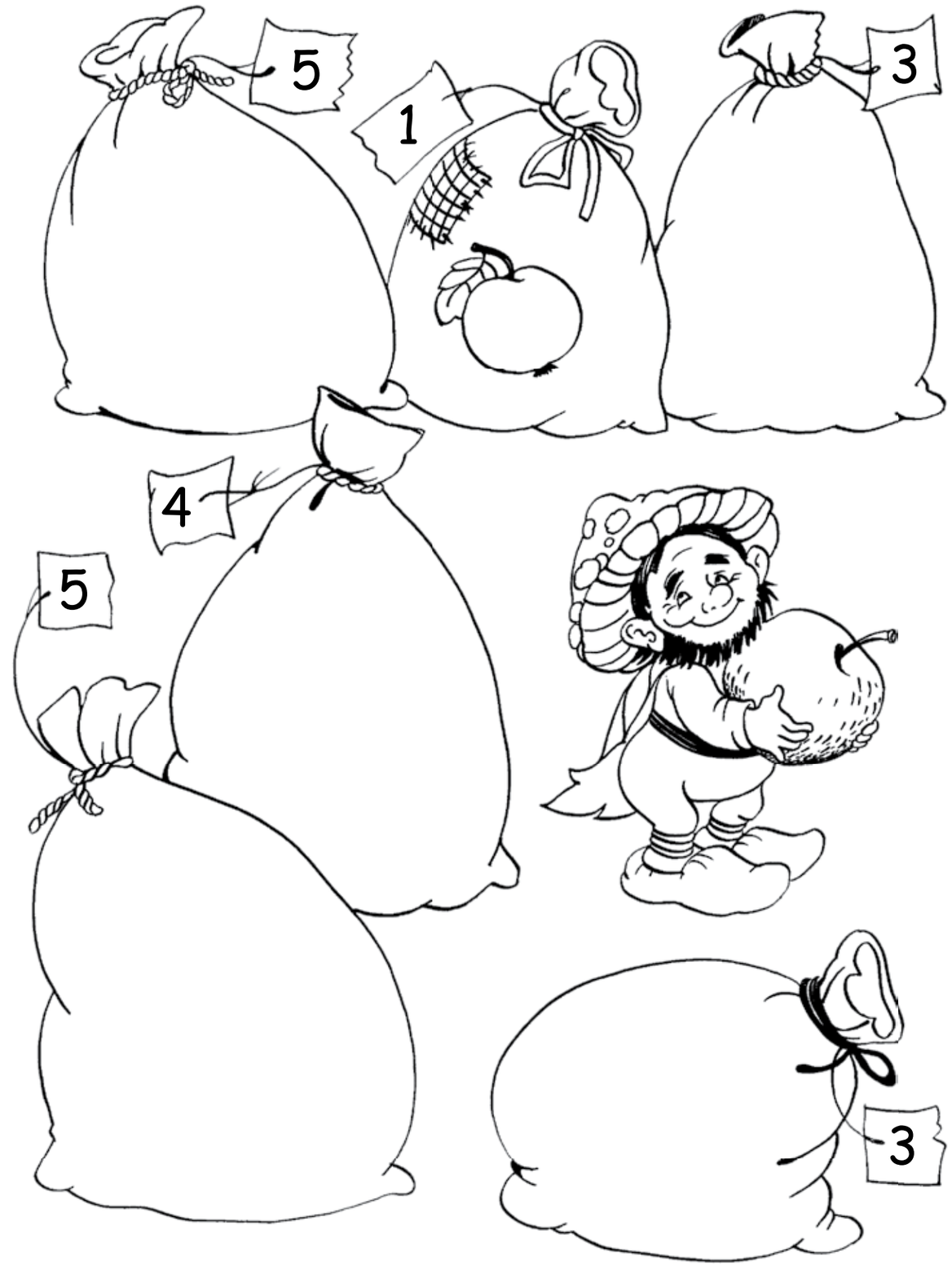

PAGAL PAVYZDĮ UŽPILDYK LANGELIUS.

	•	1			
		2			
	• • •			• •	
		4			
		5			

SUSKAIČIUOK, KIEK YRA DAIKTŲ.
IŠBRAUK NEREIKALINGUS SKAIČIUS.

1 ~~2~~ ~~3~~ ~~4~~ ~~5~~	1 2 3 4 5
1 2 3 4 5	1 2 3 4 5
1 2 3 4 5	1 2 3 4 5
1 2 3 4 5	1 2 3 4 5

KIEK VAIKŲ LAUKIA KALĖDŲ SENELIO?

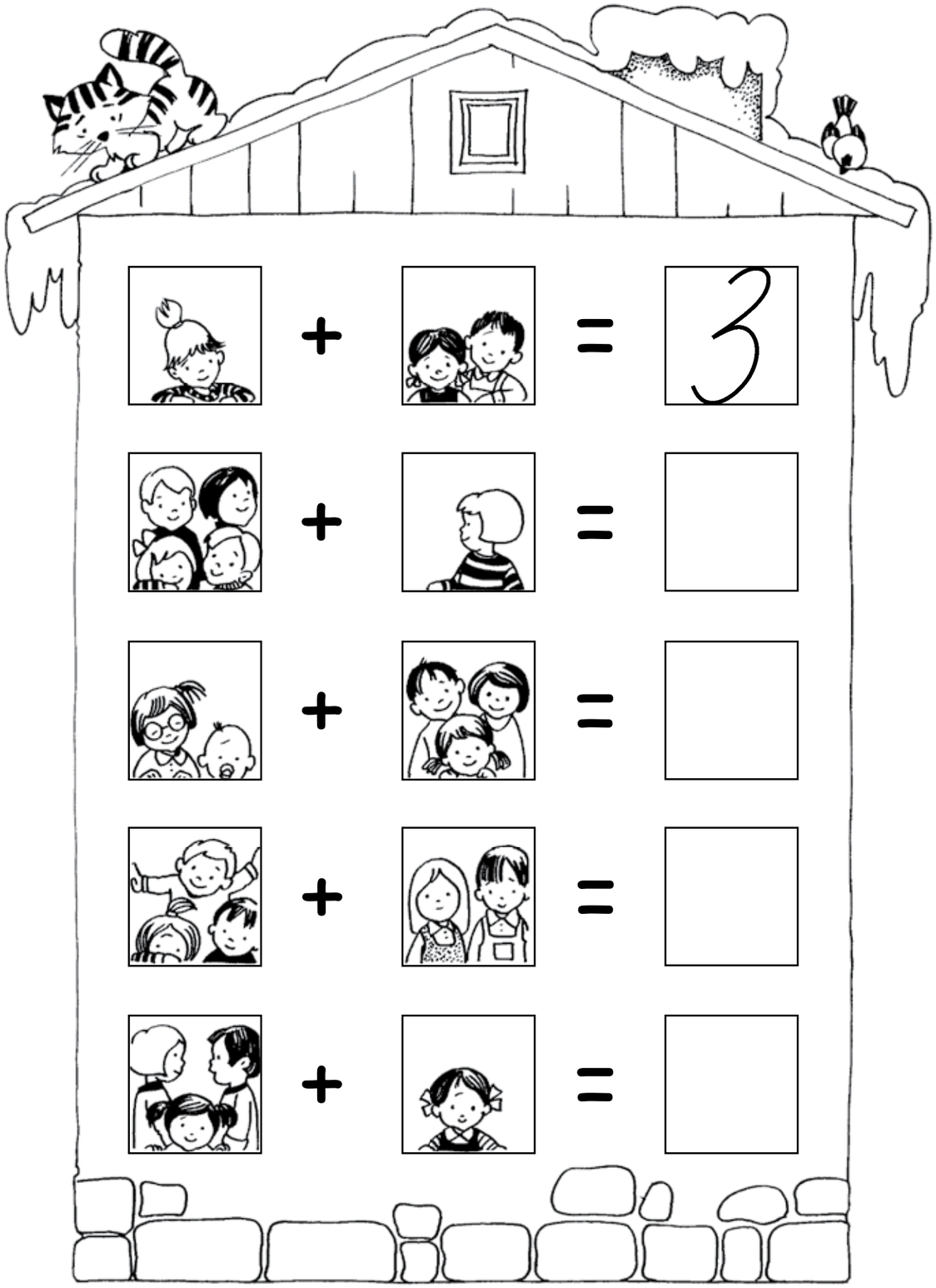

SUSKAIČIUOK DOVANĖLES, KURIAS KALĖDŲ SENELIS PARUOŠĖ VAIKAMS.

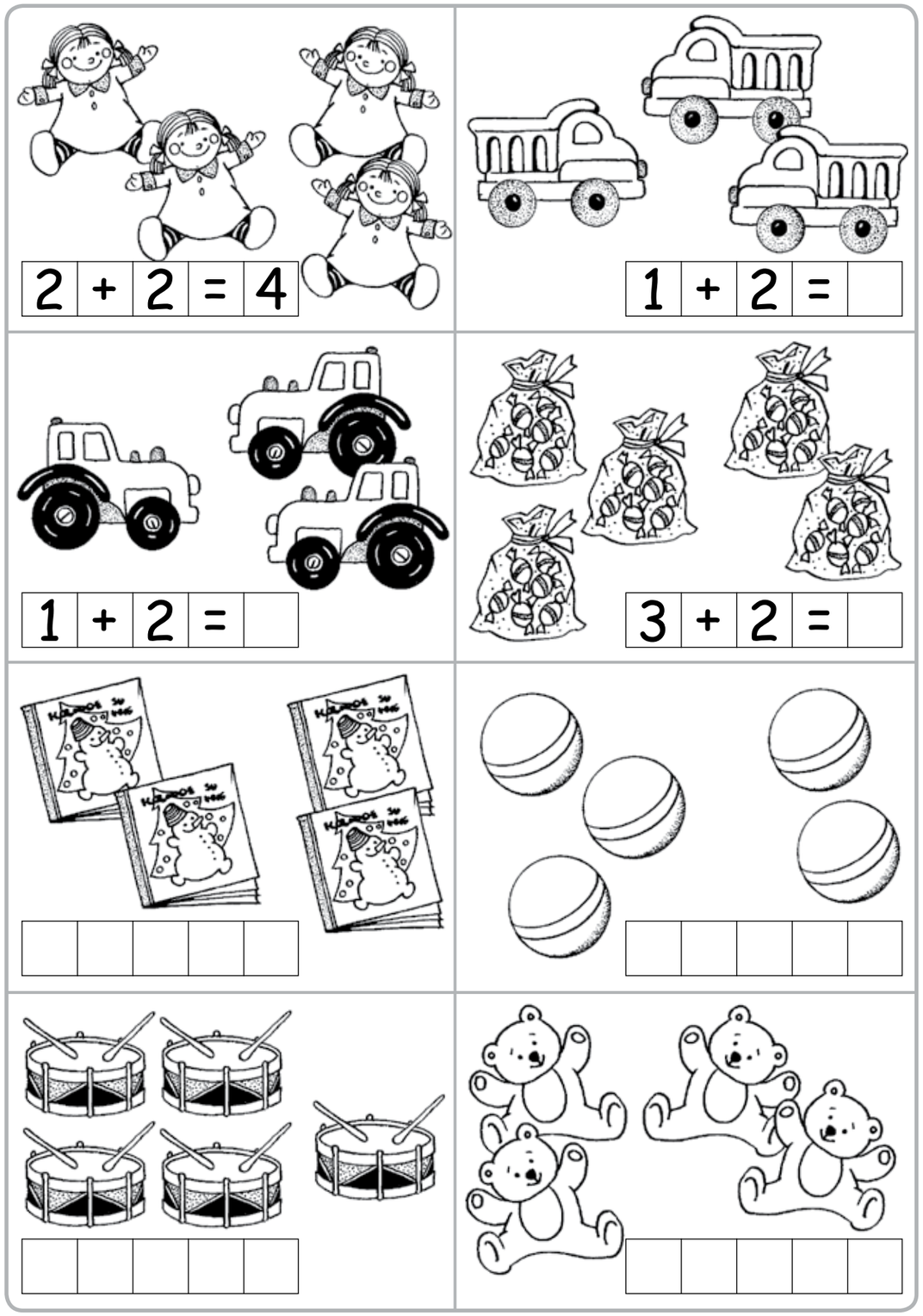

SUSKAIČIUOK.

2 - 1 = 1

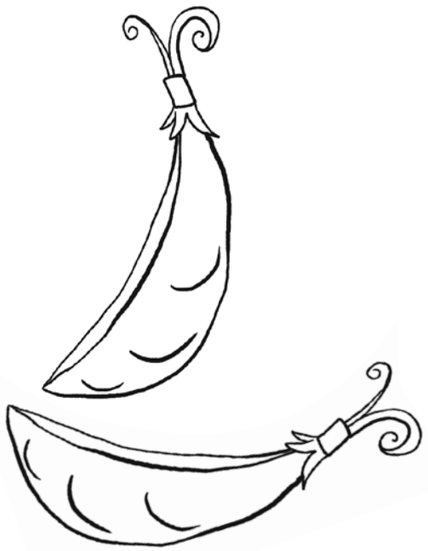

3 - 1 =

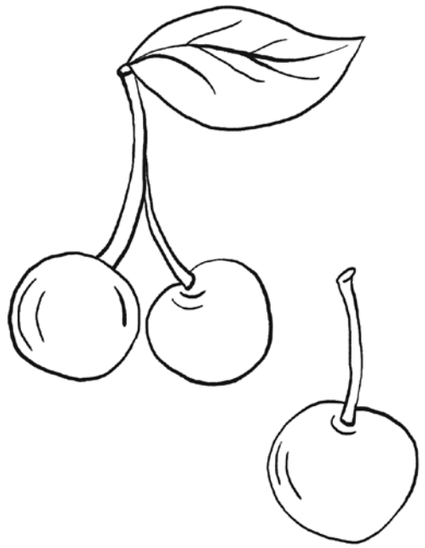

4 - 1 =

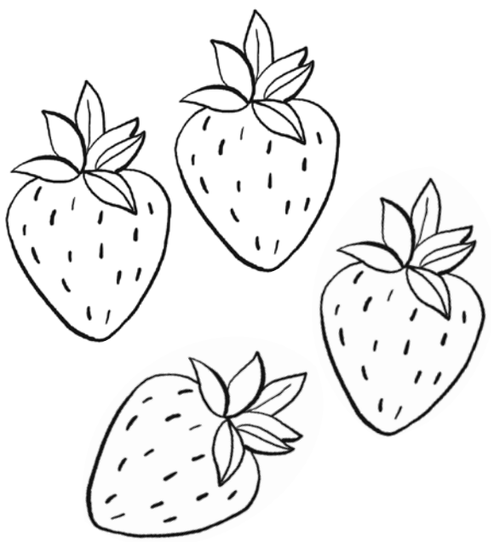

5 - 1 =

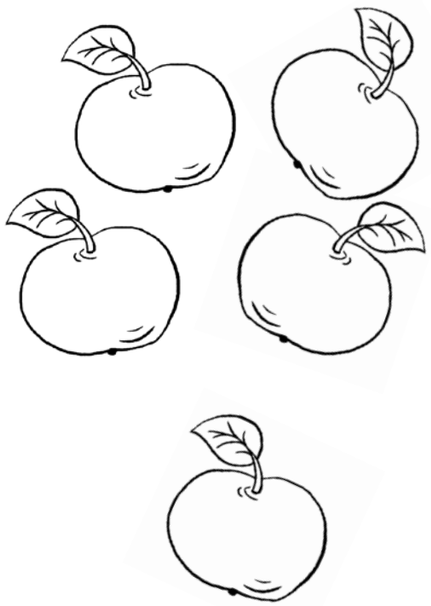

SUSKAIČIUOK.

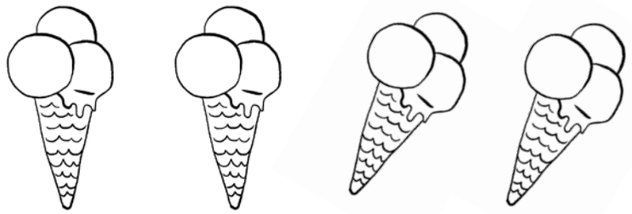

4 - 2 = 2

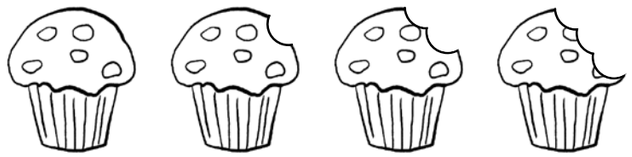

4 - 3 =

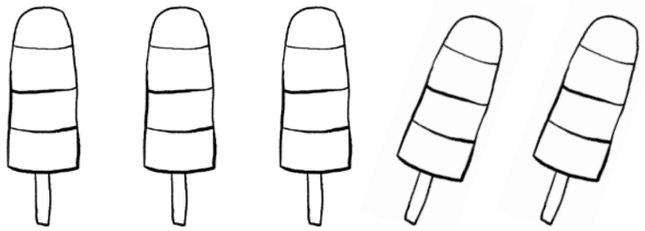

5 - 2 =

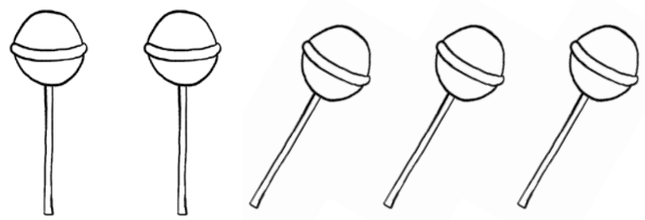

5 - 3 =

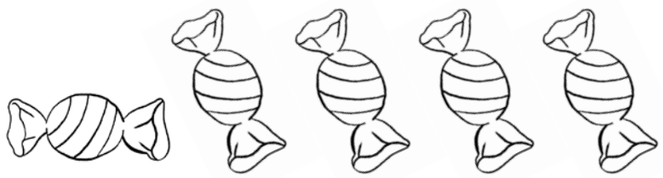

5 - 4 =

ATLIK VEIKSMUS IR SUŽINOSI, KOKIA SPALVA REIKIA SPALVINTI KIEKVIENĄ PLOTELĮ.

1 – MĖLYNA

2 – GELTONA

3 – RAUDONA

4 – ŽALIA

5 – RUDA

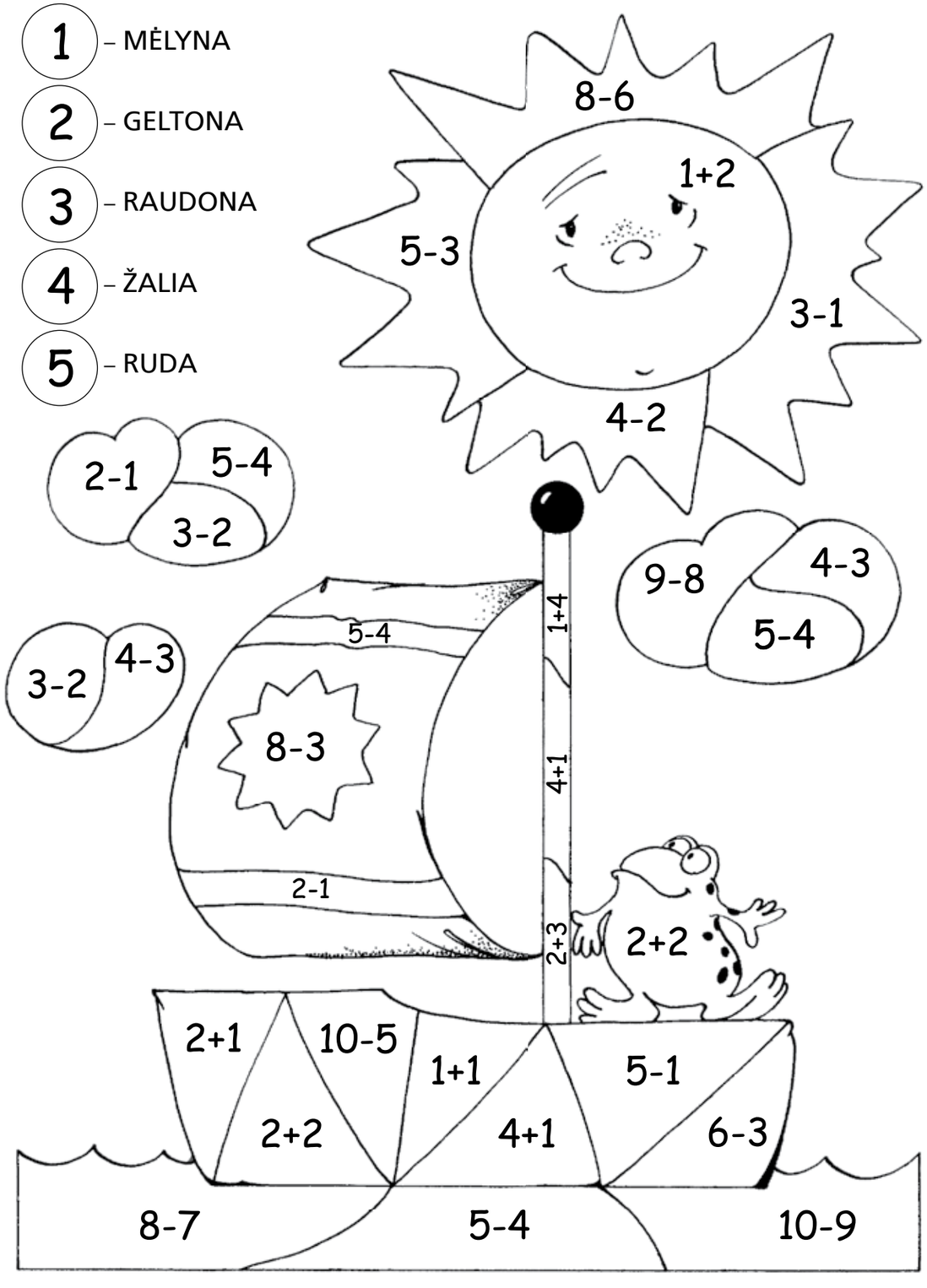

ĮRAŠYK Į LANGELIUS.

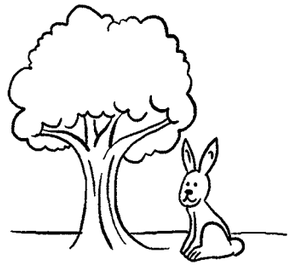

1

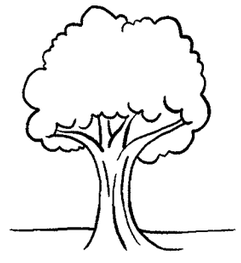

0

0	0	0	0	0											

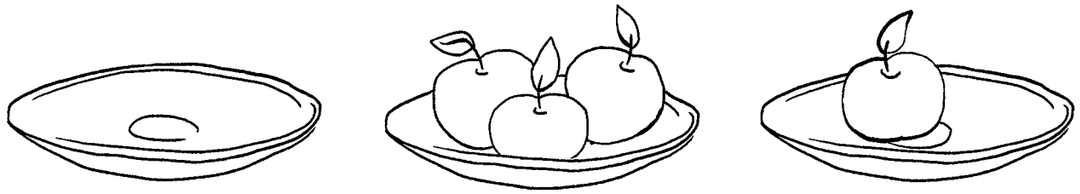

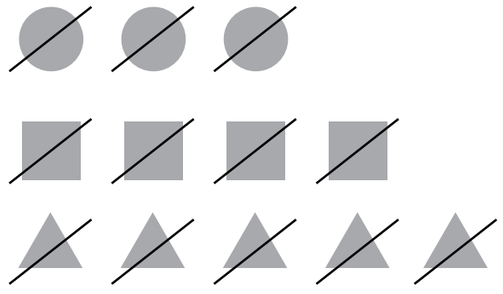

PARAŠYK, KIEK OBUOLIŲ YRA LĖKŠTĖSE.

3	-	3	=	
4	-	4	=	
5	-	5	=	

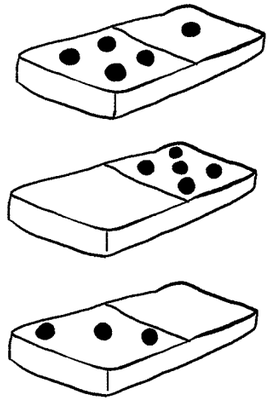

SUSKAIČIUOK.

4	+	1	=	
0	+	5	=	
3	+	0	=	